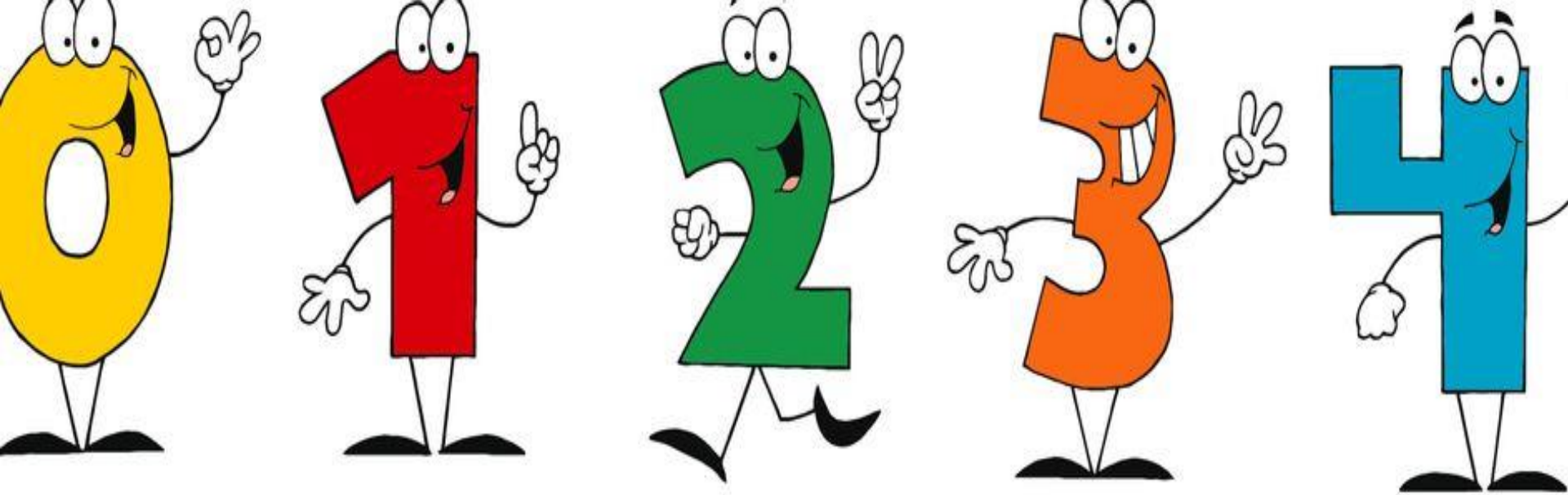

LET’S ADD using our fingers

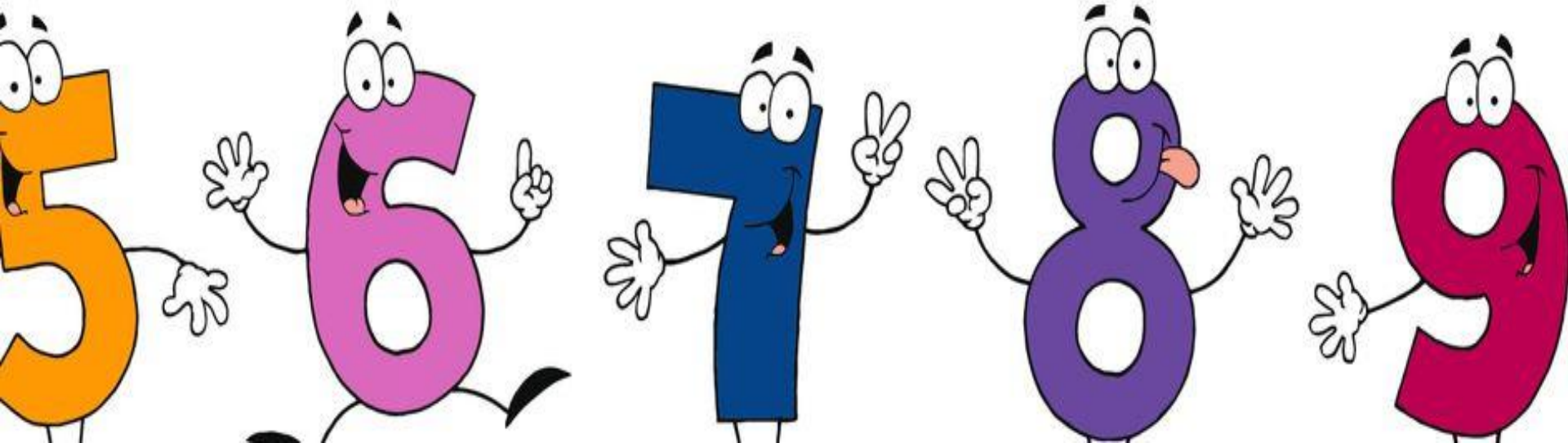

Match The Fingers With The Correct Numbers

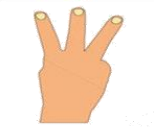

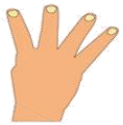

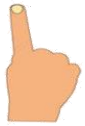

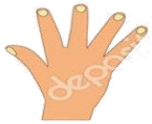

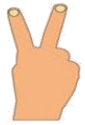

1

2

3

4

5

What Is The Total Amount of Fingers On Both Sides?

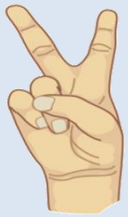 + 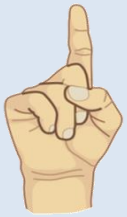 = _____

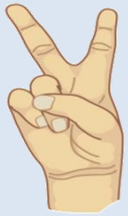 + 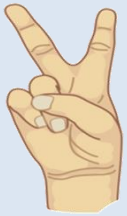 = _____

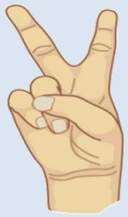 + 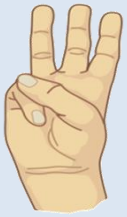 = _____

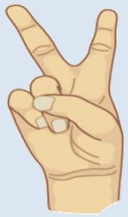 + 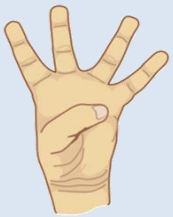 = _____

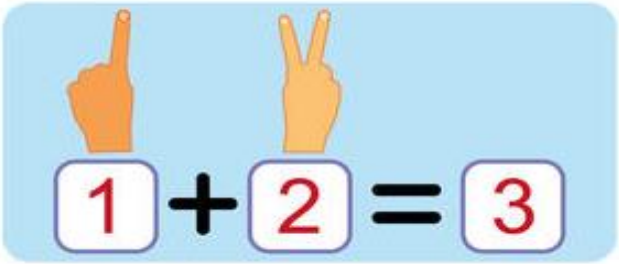
1 + 2 = 3

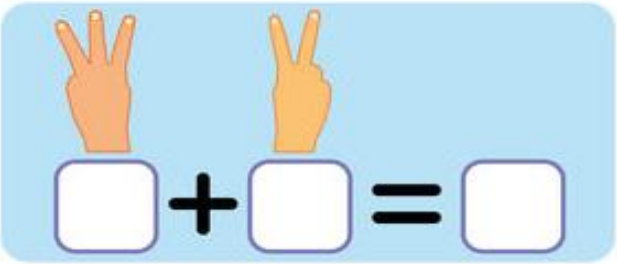
+ =

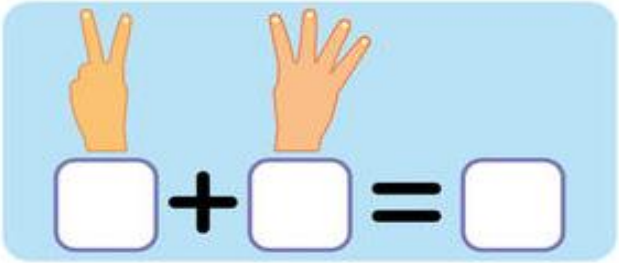
+ =

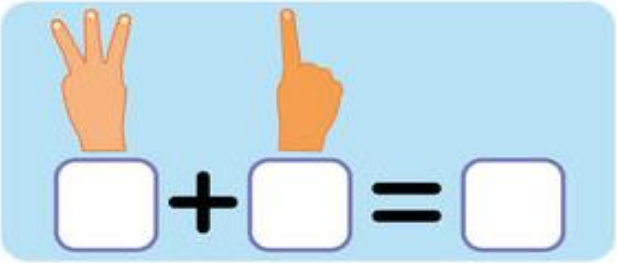
+ =

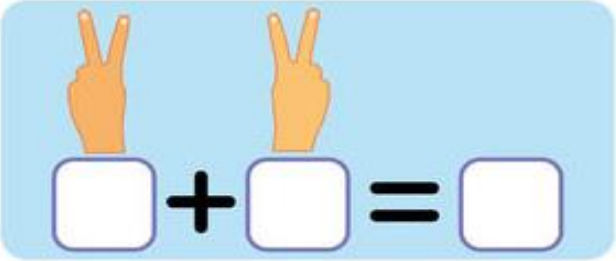
+ =

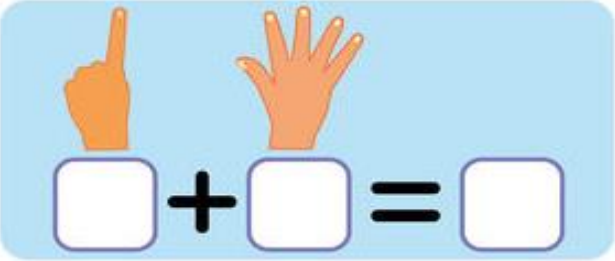
+ =

Good Job

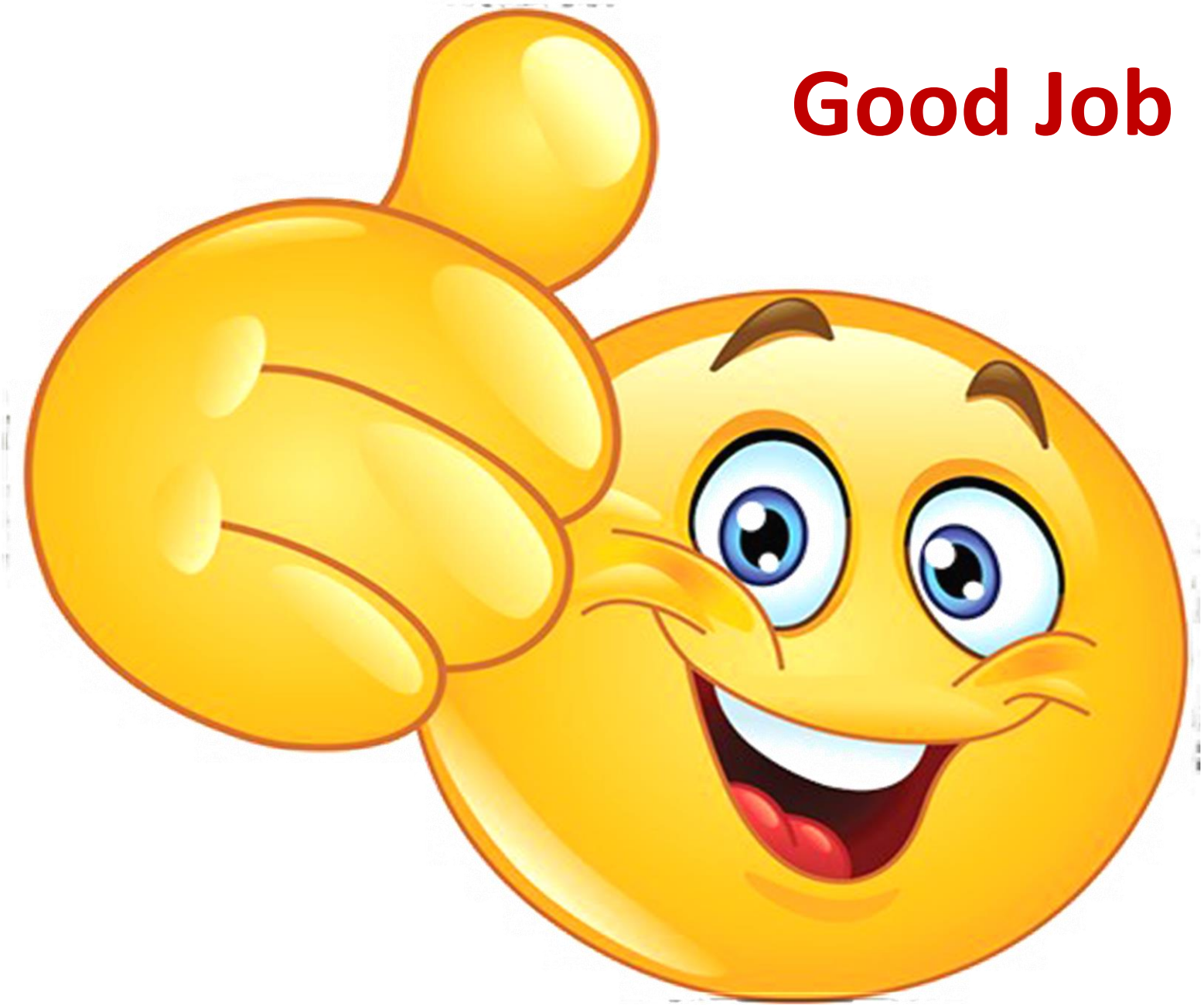

Let’s Add

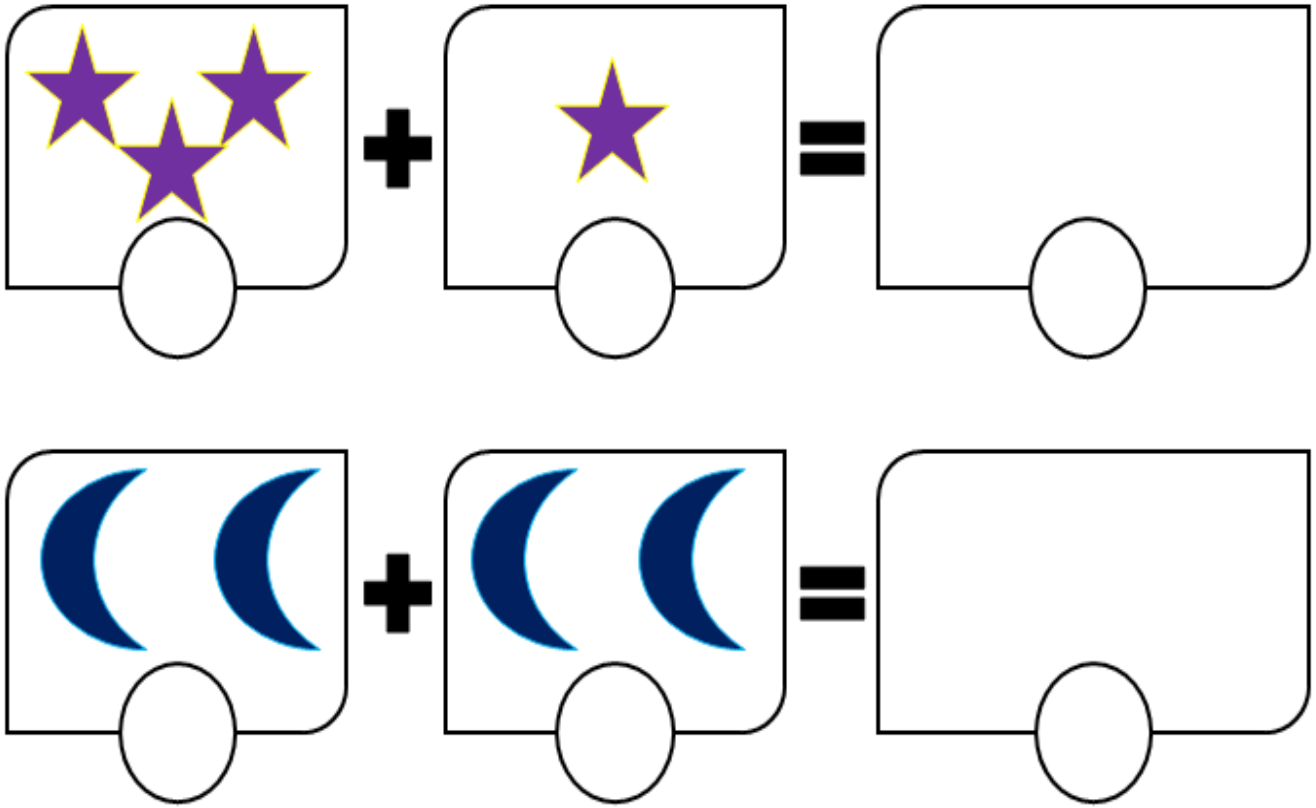

easy

Circus Math

How many of each picture do you see? Add them up and write the number in the box!

1 + 1 = ☐

2 + 2 = ☐

2 + 1 = ☐

Let’s Add

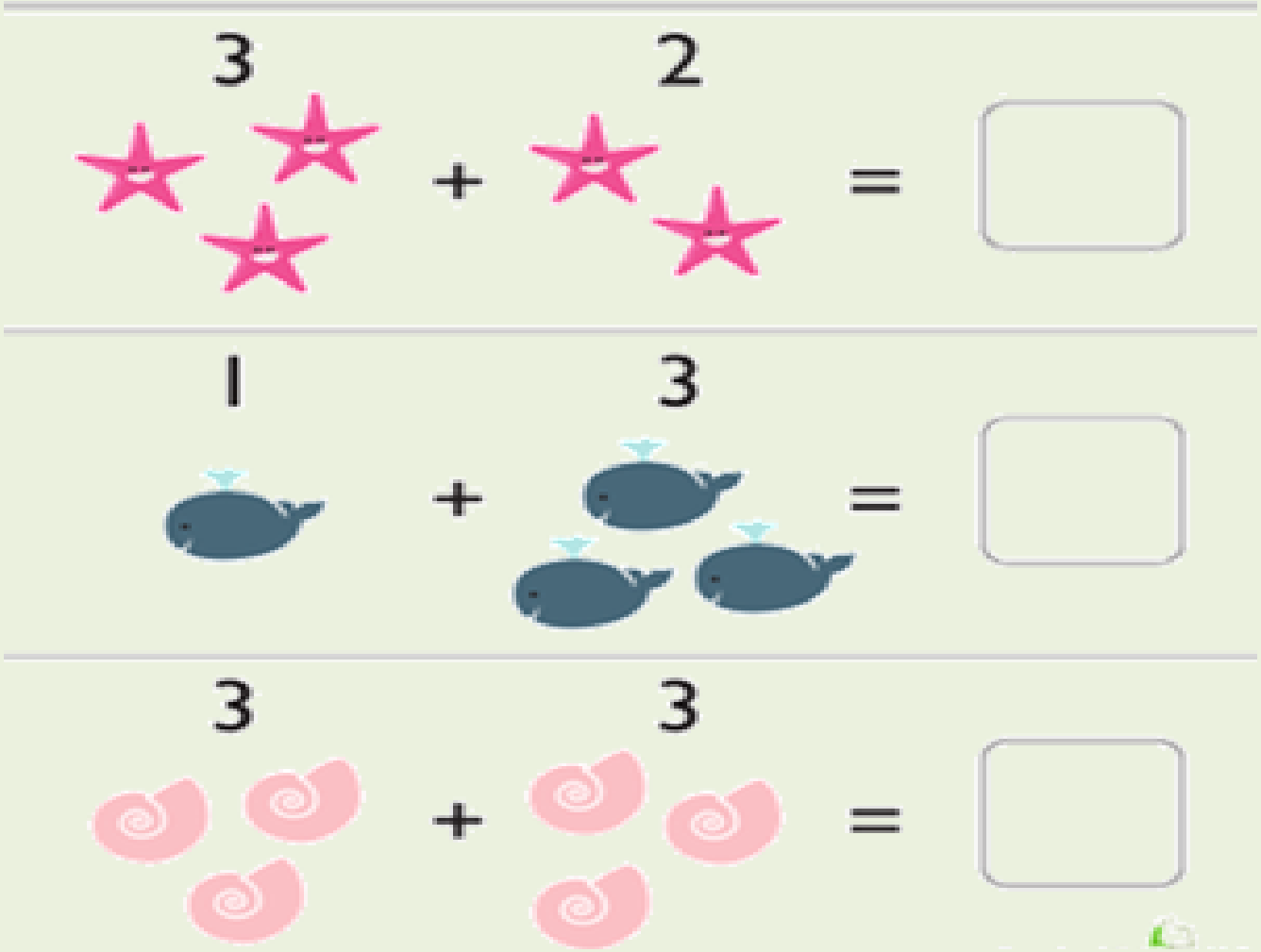

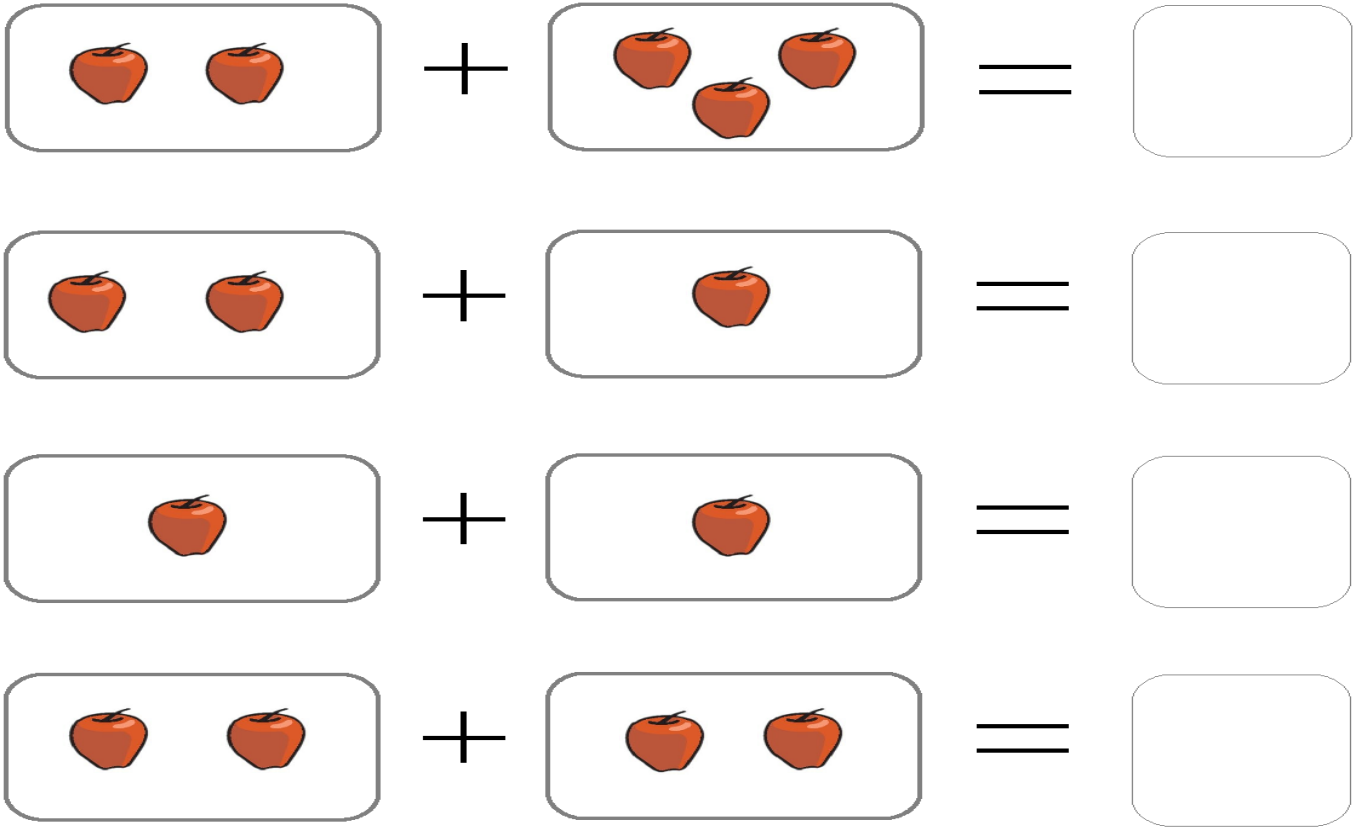

Superhero Math

Count the superhero images in each group and write the number on the line below. Write the total number of superhero images on the answer line.

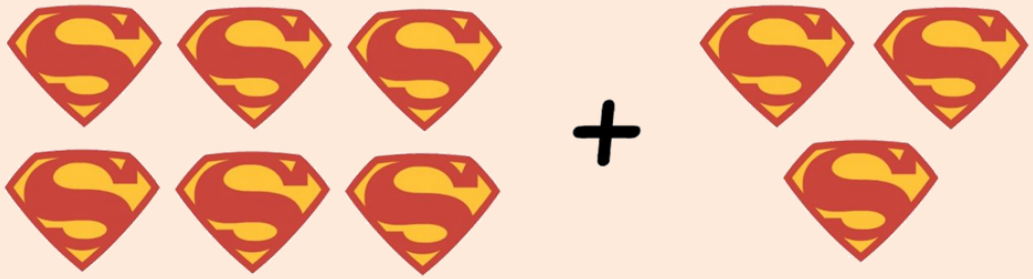

_____ + _____ = _____

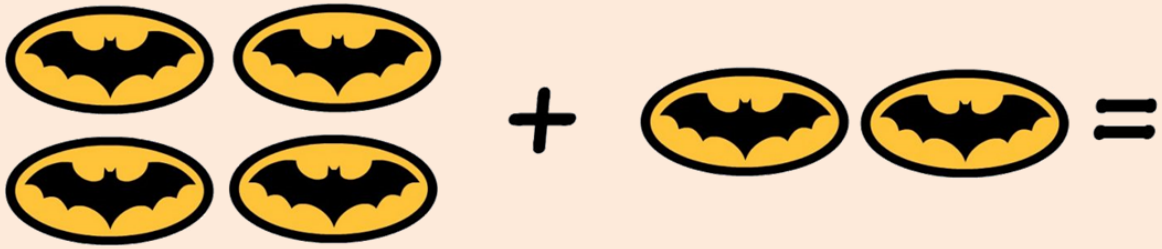

_____ + _____ = _____

Vehicle Addition

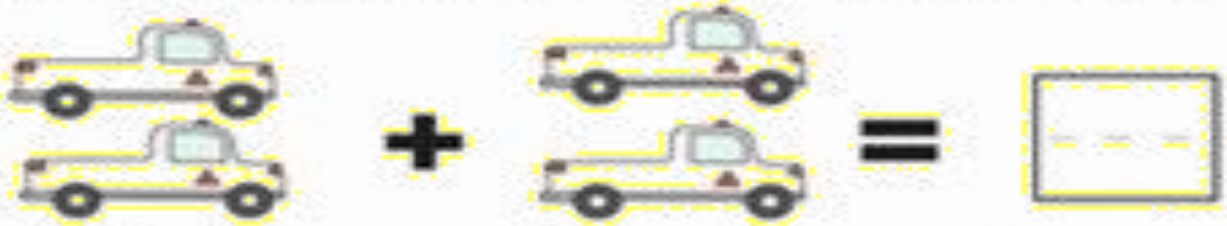

Count the vehicles to complete each addition problem.
Write your answer in the box.

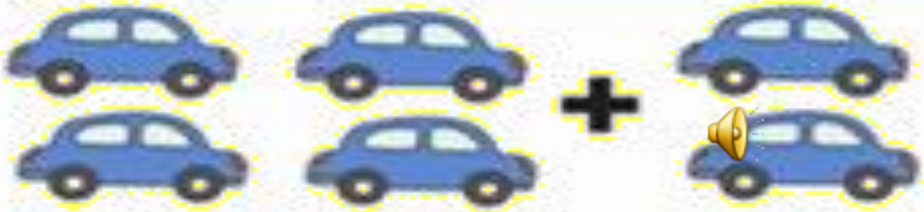

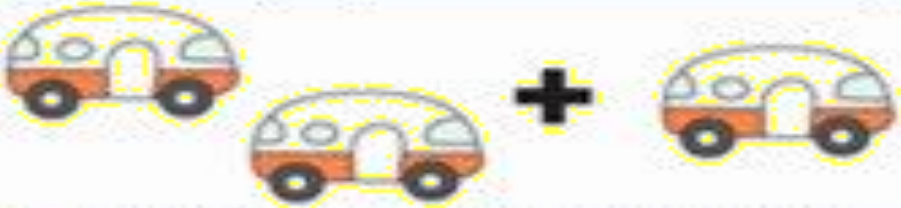

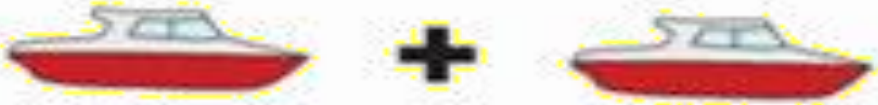

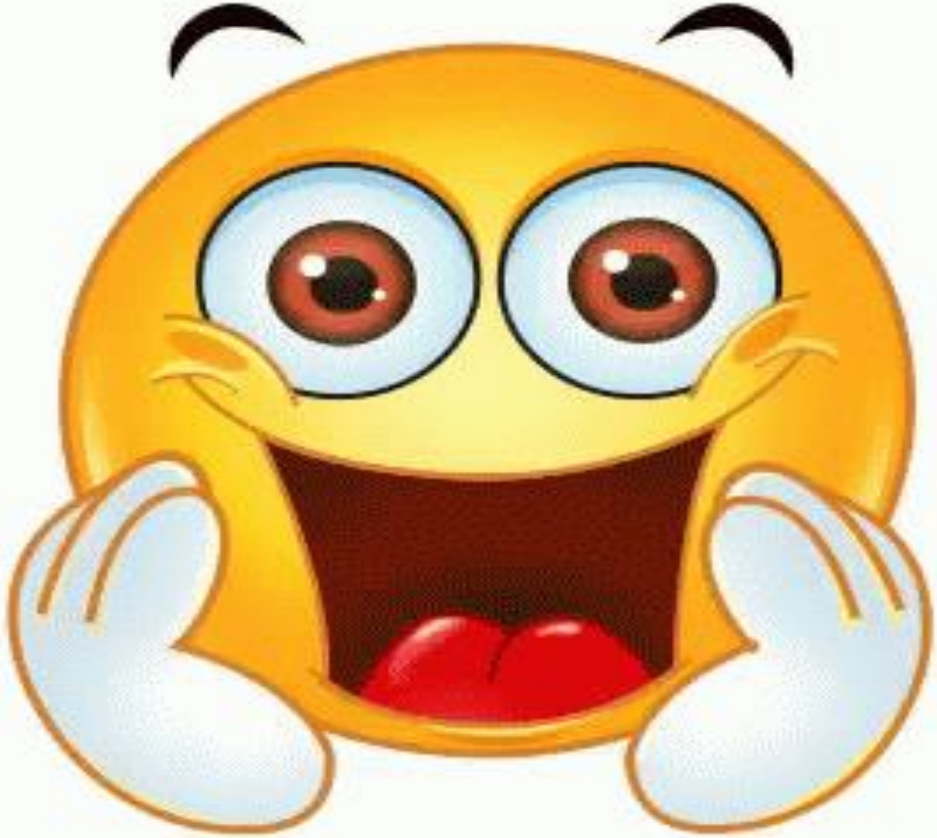